Music Theory Online

Grade 1. Key signatures

Question 1

Name the major keys that have these key signatures.

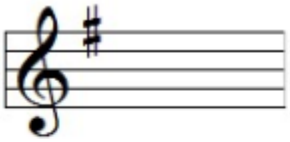

Key: ..... major

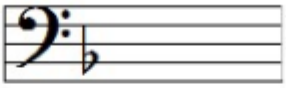

Key: ..... major

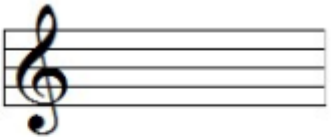

Key: ..... major

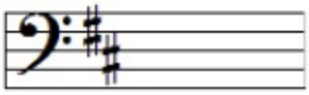

Key: ..... major

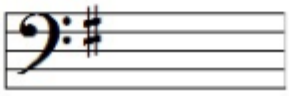

Key: ..... major

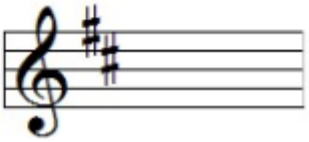

Key: ..... major

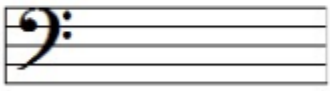

Key: ..... major

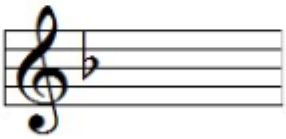

Key: ..... major

Question 2

Add the clefs and key signatures needed to make these scales.

F major

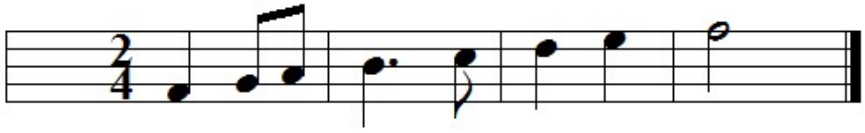

C major

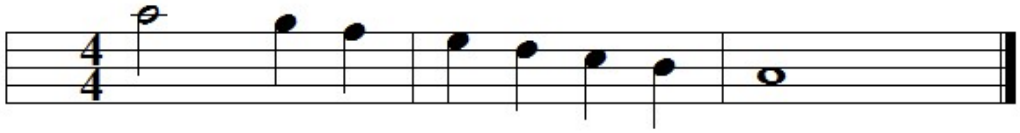

D major

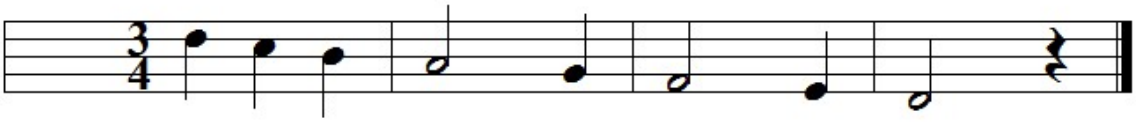

G major

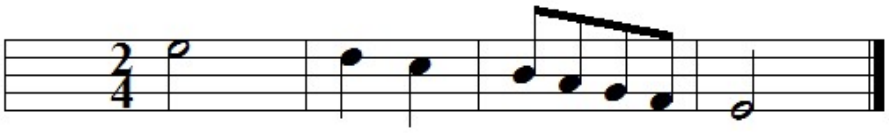

Question 3

Name the key of each of these scales. Also draw a bracket over each pair of notes making a semitone.

Key…….

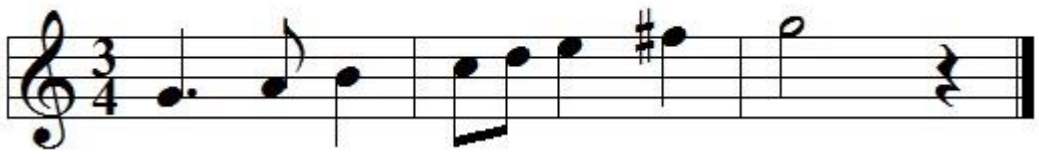

Key……

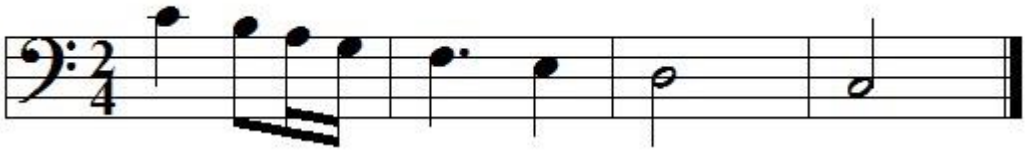

Key……..

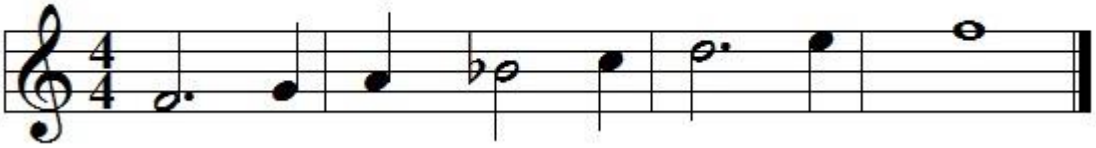

Now check your answers with the MTO website.